NYSMTA – DISTRICT 4
Theory Test - Level Four - Sample

1.

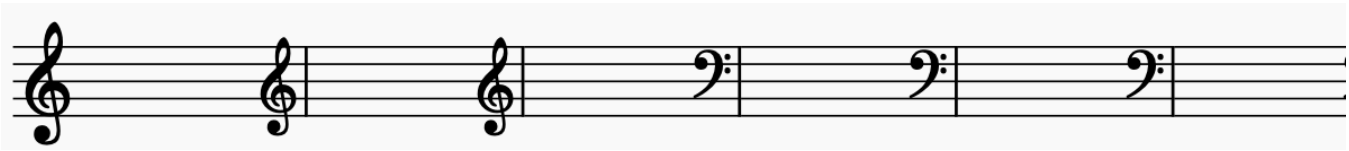

Draw these Key signatures: (6 points)

Eb Major e minor Bb Major a minor d minor A Major

2.

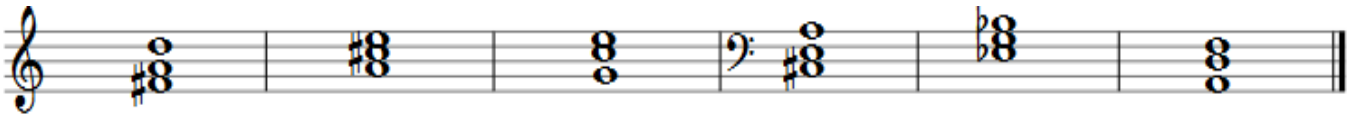

Name the triads (letter name of the root), their quality (Maj or min), and the position of the triads ("R" for root, "1st" for first inversion, "2nd" for second inversion.) Your answer should have three parts: For example: G Maj 2nd. (9 points, each answer 1.5pts(.5x3)

_____

3.

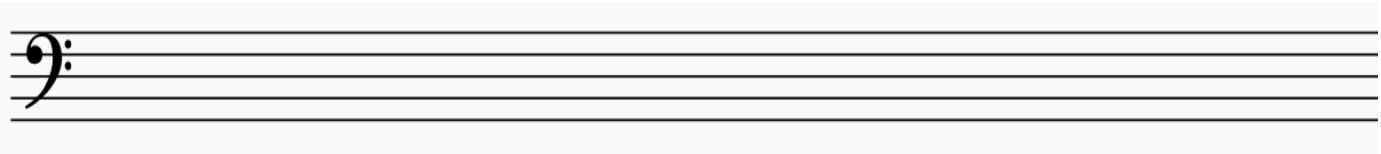

Notate the ascending and descending relative melodic minor scale to F Major. Do not use a key signature but rather put accidentals where they belong. (5 points)

4.

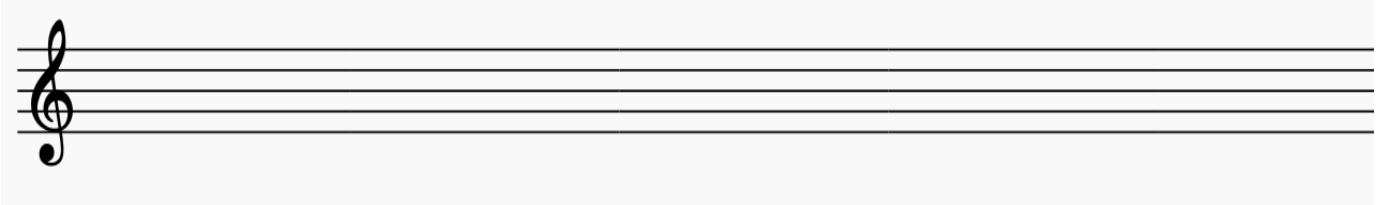

Notate the ascending and descending natural D minor scale. Do not use a key signature but rather put accidentals where they belong. (5 points)

5.

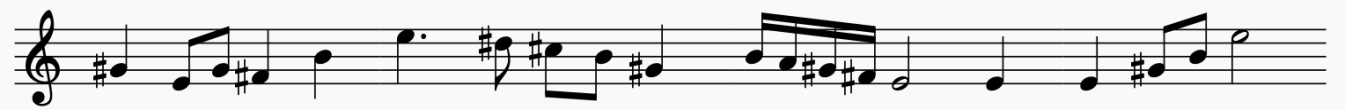

The following example is four bars long. **a)** Fill in the correct time signature (1pt); **b)** Name the key (1pt); **c)** Add bar lines; **d)** Write the counts for each measure (4pts)

(6 points)

a) Time Signature _____ **b)** Key of _____

d) _____

6.

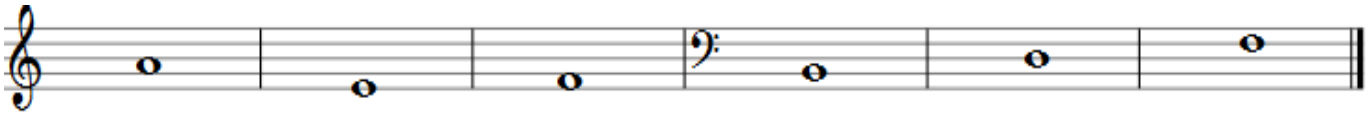

Notate a note <u>above</u> the given note to make the interval. (6 points)

P 5th **m 3rd** **M 6th** **P 8va** **M 3rd** **P 4th**

7.

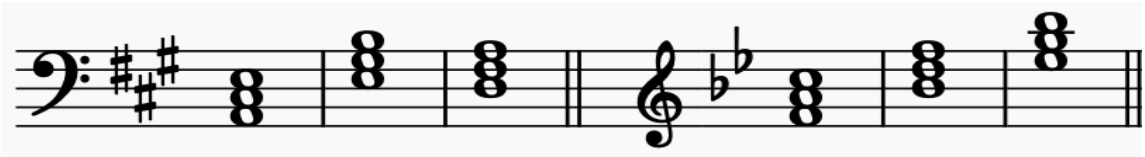

Label the root position primary triads: I, IV, V: (6 points)

_____

8.

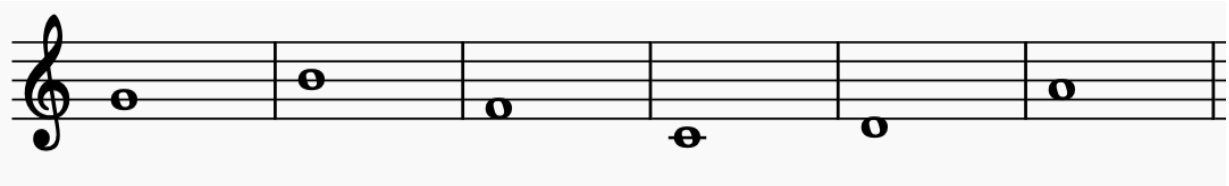

Label the scale degrees: 1-7 (not all 7 are shown below): (6 points)

_____

9. Match the terms in the left column by writing the number of the correct sign or term from the right column. (11 points)

Allegretto	_____	1.	Stress each note
Leggiero	_____	2.	A broken chord
Marcato	_____	3.	V7
Andantino	_____	4.	A little lively
Arpeggio	_____	5.	In a singing manor
Cantabile	_____	6.	Closing passage
Tonic	_____	7.	Lightly
Coda	_____	8.	A musical form, a dance in ¾ time
Minuet	_____	9.	I
Dominant	_____	10.	A litter faster than walking speed
Subdominant	_____	11.	IV