NYSMTA – DISTRICT 4
Theory Test - Level Three - Sample

1. The following examples are four bars long. **a)** Fill in the correct time signature on the staff (2pts); **b)** Label the key signature (2pts); **c)** Add bar lines; **d)** Write the counts for each measure under the notes (1pt/bar). (12 points)

a)

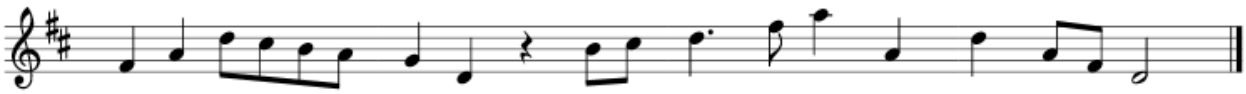

b) key of: _____

d) _____

a)

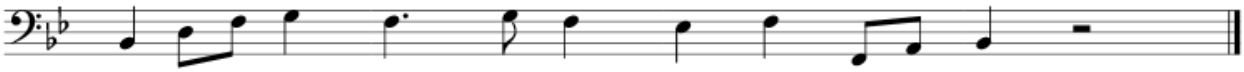

b) key of: _____

d) _____

2.

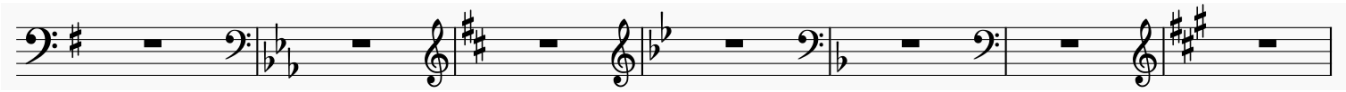

Label the Major Key Signatures: (14 points)

_____

3. Notate the following scales going up and down. Use accidentals, no key signatures. (15 points)

<u>The relative melodic minor scale to C Major</u>

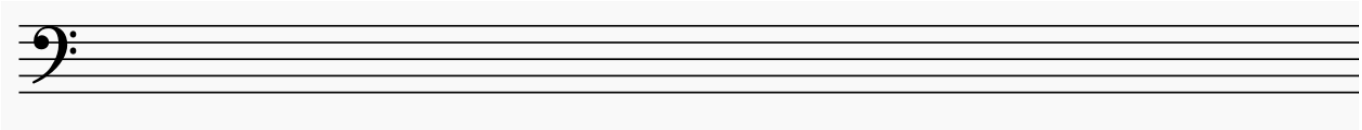

<u>E flat Major Scale</u>

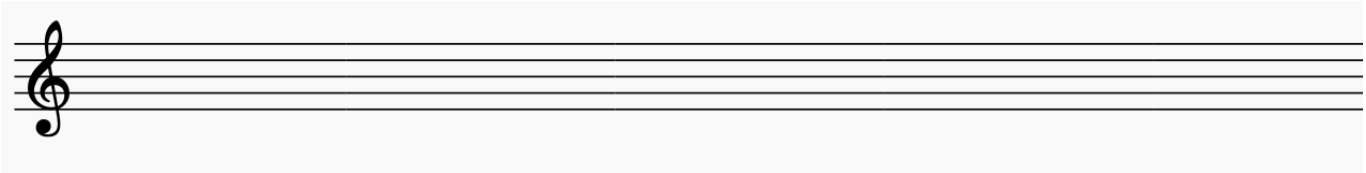

<u>E harmonic minor scale</u>

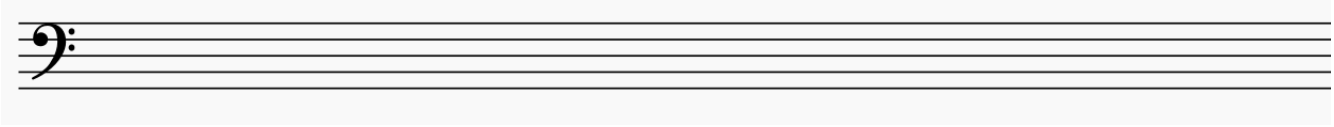

4.

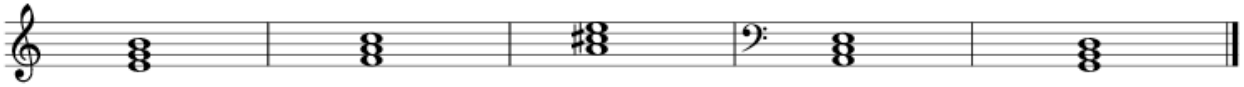

Name these triads (the letter name of the root) and their quality (Maj. or min.).
(For ex. AMaj.) (10 points)

_____

5.

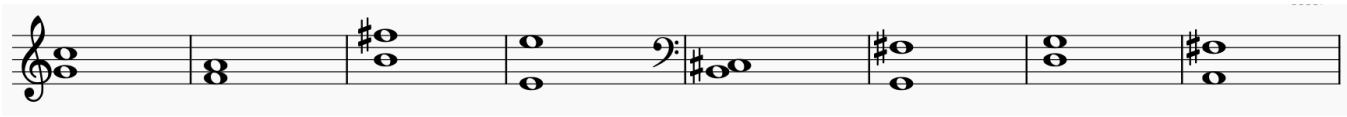

Label the size and quality (Major or Perfect) of the following intervals (for ex. M3, P4) (8 points)

_____

6. Match the terms in the left column by writing the number of the correct sign or term from the right column. (11 points)

Sub dominant	_____	1.	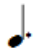
Dominant	_____	2.	I
Andante	_____	3.	Moderately
Dolce	_____	4.	V
Moderato	_____	5.	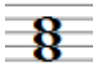
Tonic	_____	6.	Very loud
Binary Form	_____	7.	Walking speed
Dotted quarter note	_____	8.	AB
ff	_____	9.	Fast, happily
Triad	_____	10.	IV
Allegro	_____	11.	Sweetly